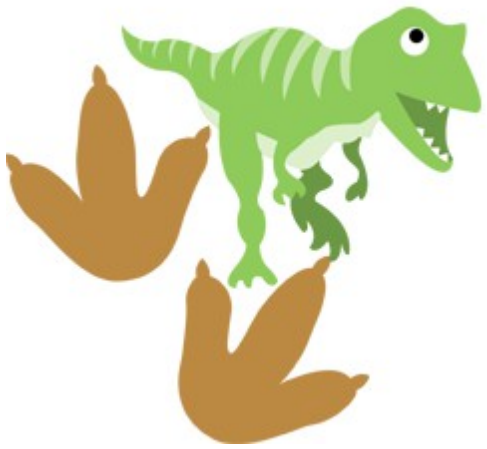

Dinosaur Pack Part 4

Thanks for stopping by and downloading my Dinosaur Pack. Be sure to download Part 1, 2, 3 & Tot Pack 1 & 2. Also get the companion pack from Royal Baloo.

These printables are provided *FREE* of charge. Please do share my printables. But please remember that all of my printables are for personal use. You cannot claim these printables or sell them as your own. All the printables and pictures are the property of 3 Dinosaurs.

Please DO

Download the files to your computers and print them off for personal use.
Direct people to the blog or site when sharing with others.
Give proper credit back to 3 Dinosaurs when blogging about our files.

You May Not

Link directly to the pdf file.
Alter my files in any way.
Store them on your website in any format.
Seek to use these to drive traffic to your site or sell them in any way.
Print off and sell them to others.

Please remember this is about being Honest.

I reserve the right to change this policy at any time.

Please read the Terms of Use. If you have any questions please let me know.

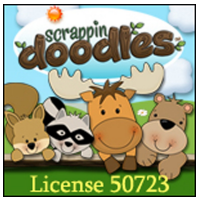

Thanks! 3Dinosaurs.com

Graphics from: Dinosaurs - Soft Colors & Dinosaur Stamps
By Pixel Paper Prints from My Grapfico;

Green Dinosaur by Tuty Triana;

little bit DINOSAURS by N3rdyGirlDesigns
Scrappin Doodles

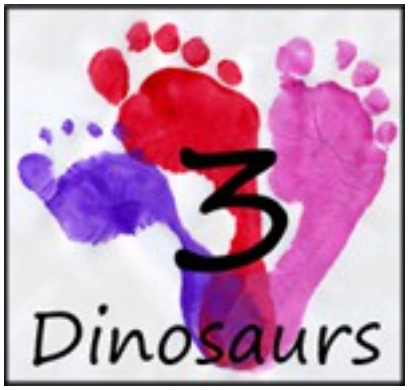

Size Sequencing

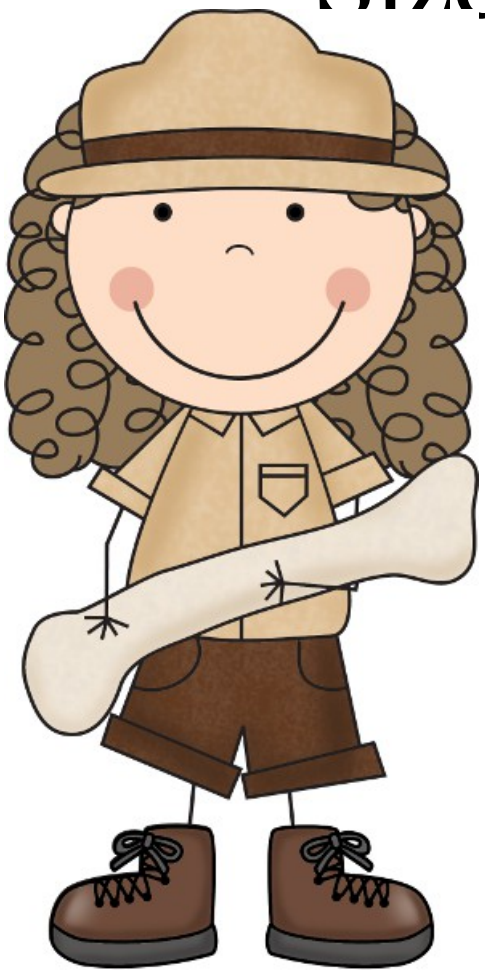

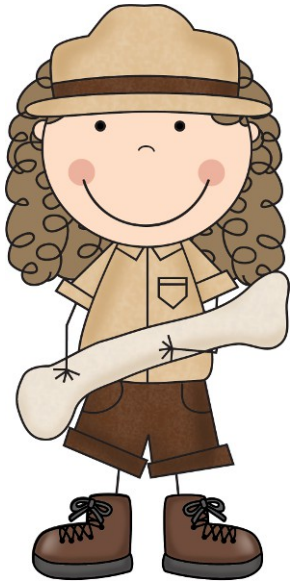

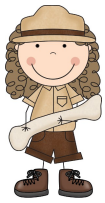

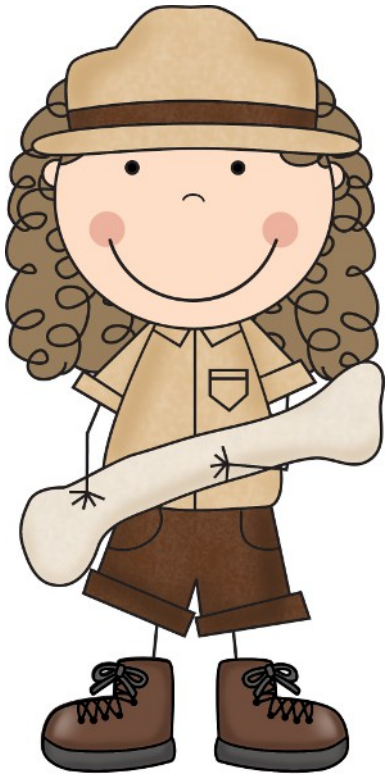

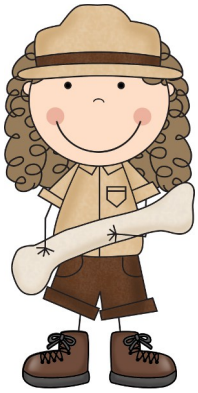

Created by Cassie @ 3Dinosaurs.com

Size Sequencing

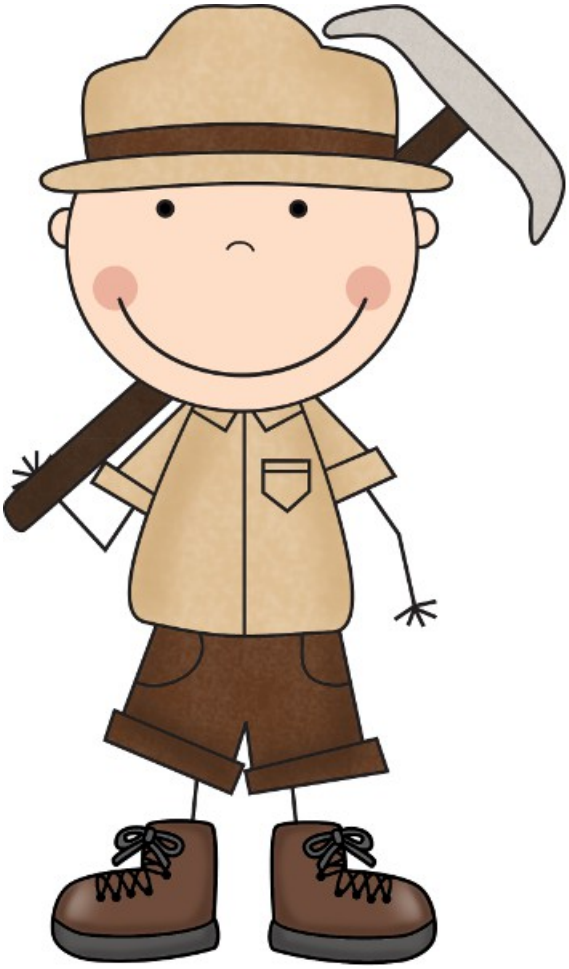

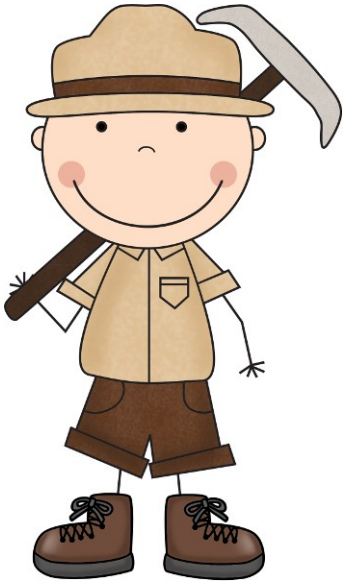

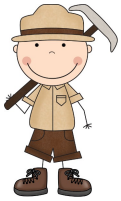

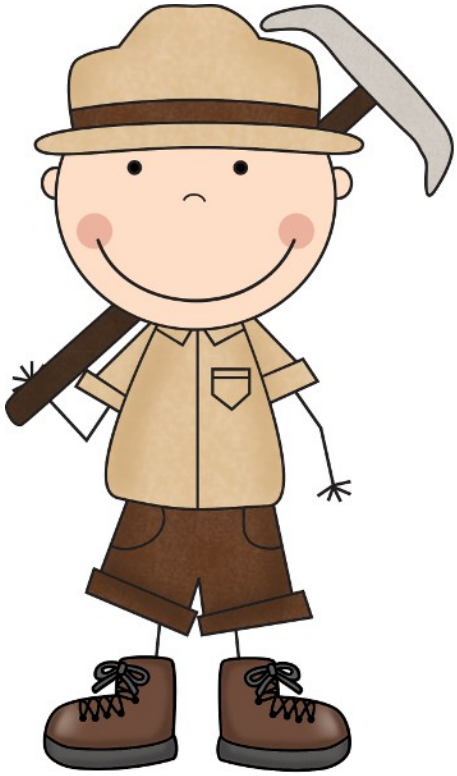

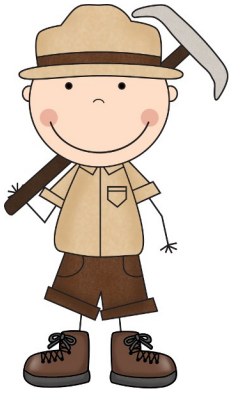

Created by Cassie @ 3Dinosaurs.com

Writing

Fossil

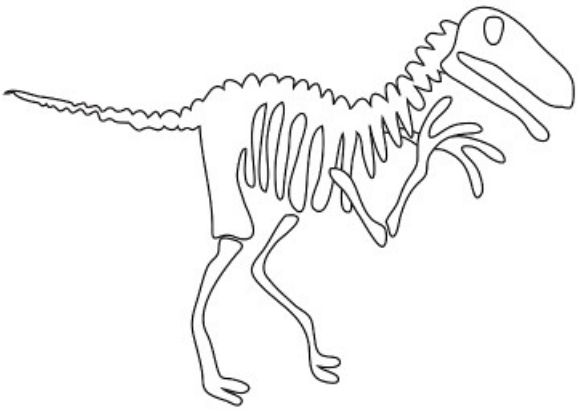

Write a sentence about a fossil.

Created by Cassie @ 3Dinosaurs.com

Writing

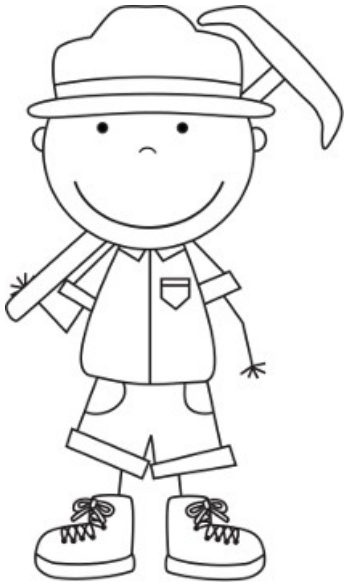

Paleontologist

Write a sentence about being a paleontologists.

Created by Cassie @ 3Dinosaurs.com

Writing

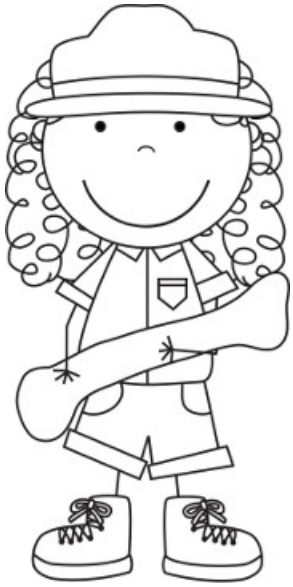

Paleontologist

Write a sentence about being a paleontologists.

Created by Cassie @ 3Dinosaurs.com

Writing

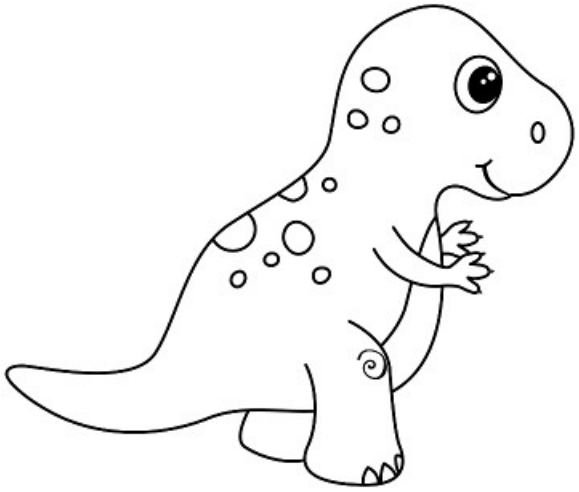

T-rex

Write a sentence about a tyrannosaurus.

Created by Cassie @ 3Dinosaurs.com

Writing

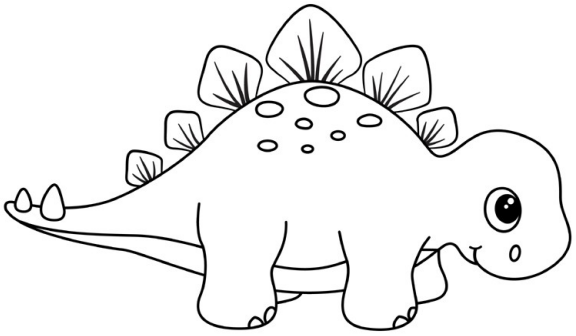

stegosaurus

Write a sentence about stegosaurus.

Created by Cassie @ 3Dinosaurs.com

V v

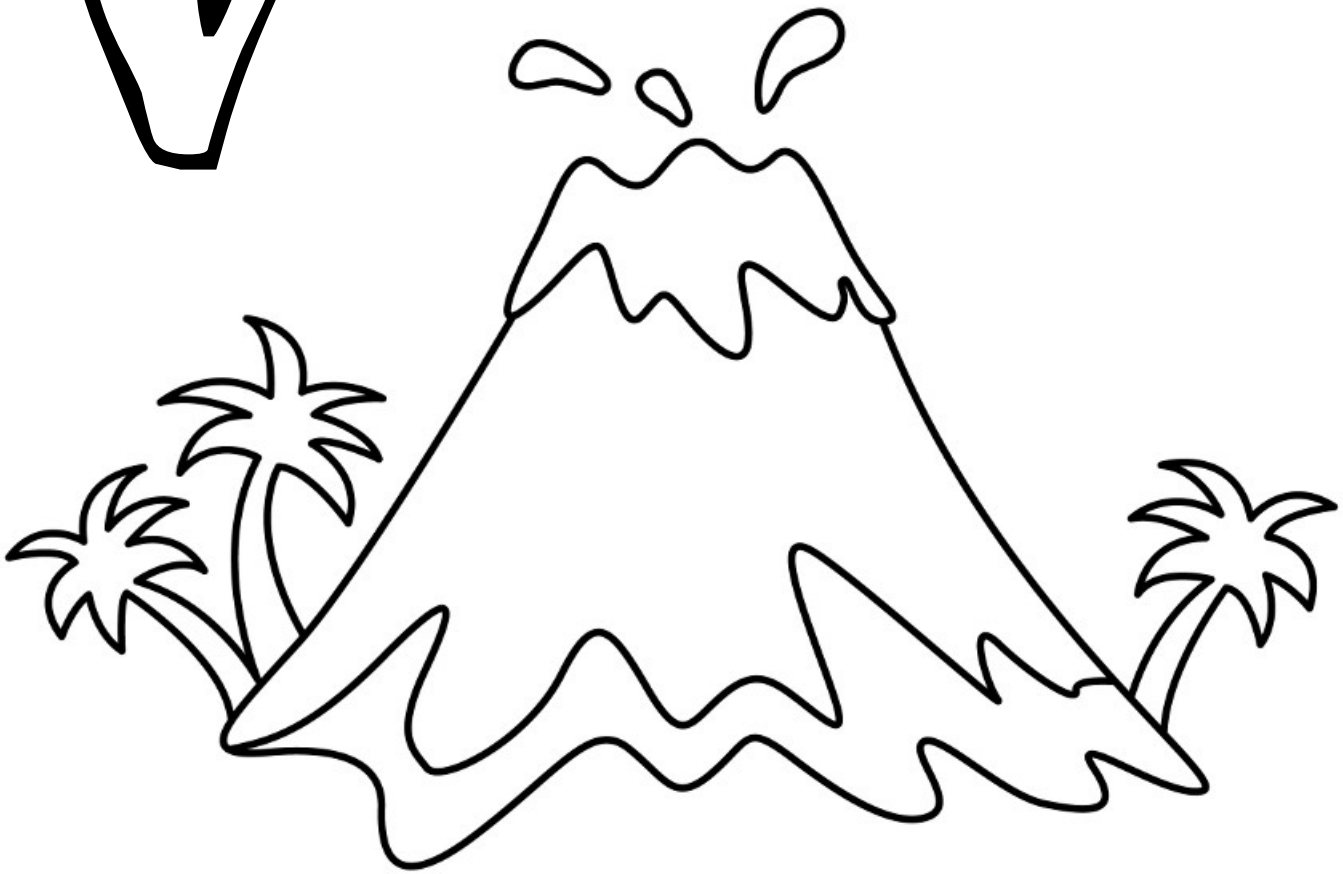

V is for volcano.

Created by Cassie @ 3Dinosaurs.com

Aa

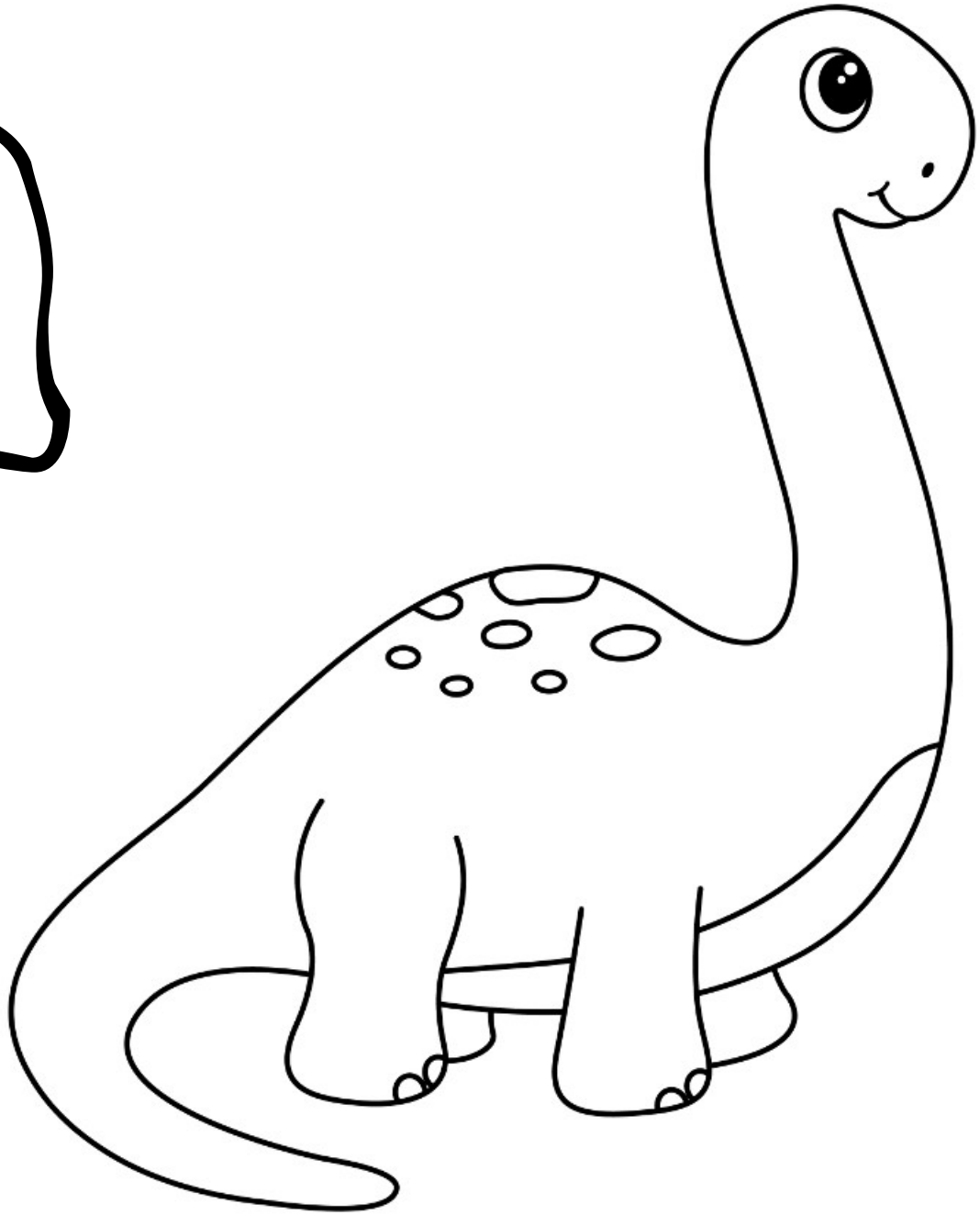

A is for apatosaurus.

Created by Cassie @ 3Dinosaurs.com

Ff

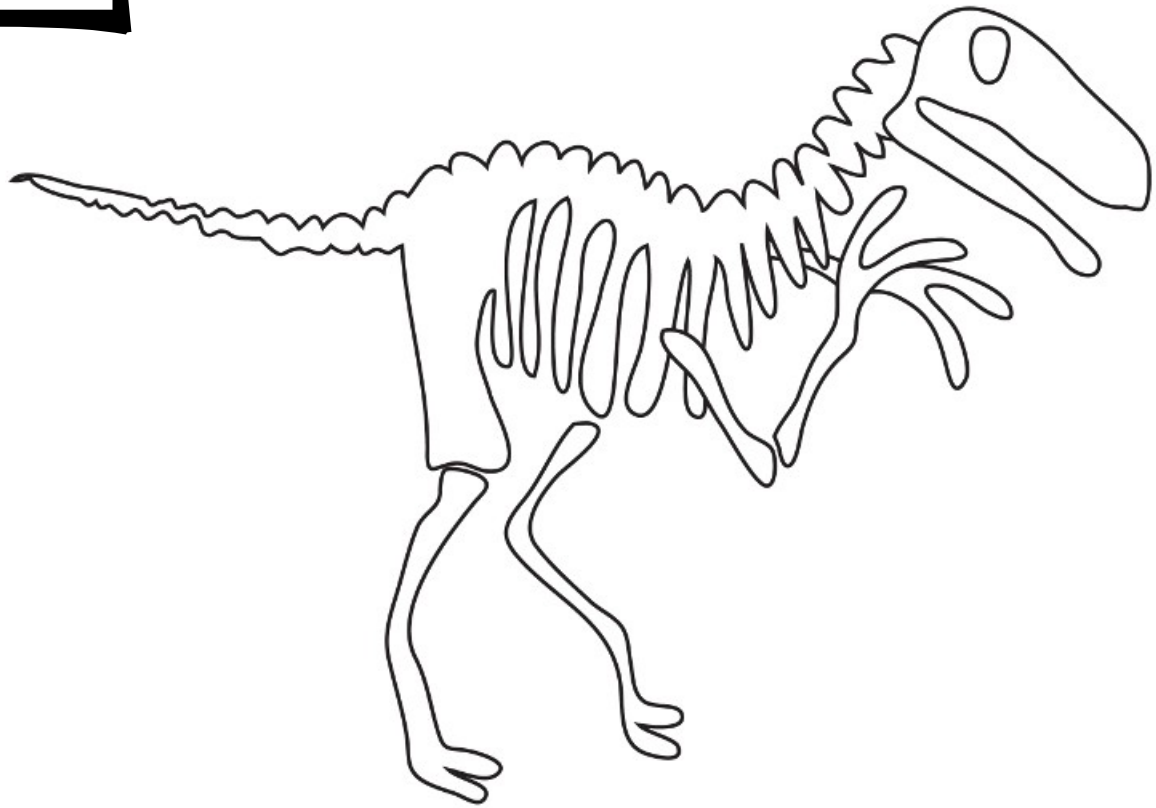

F is for fossil.

Created by Cassie @ 3Dinosaurs.com

Tt

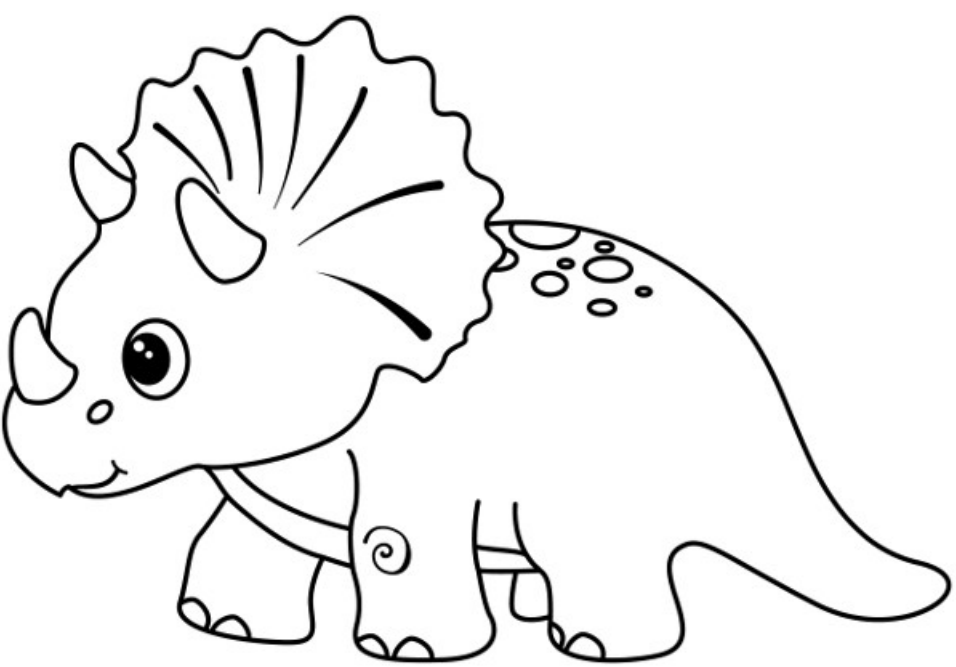

T is for

triceratops

Created by Cassie @ 3Dinosaurs.com

Ee

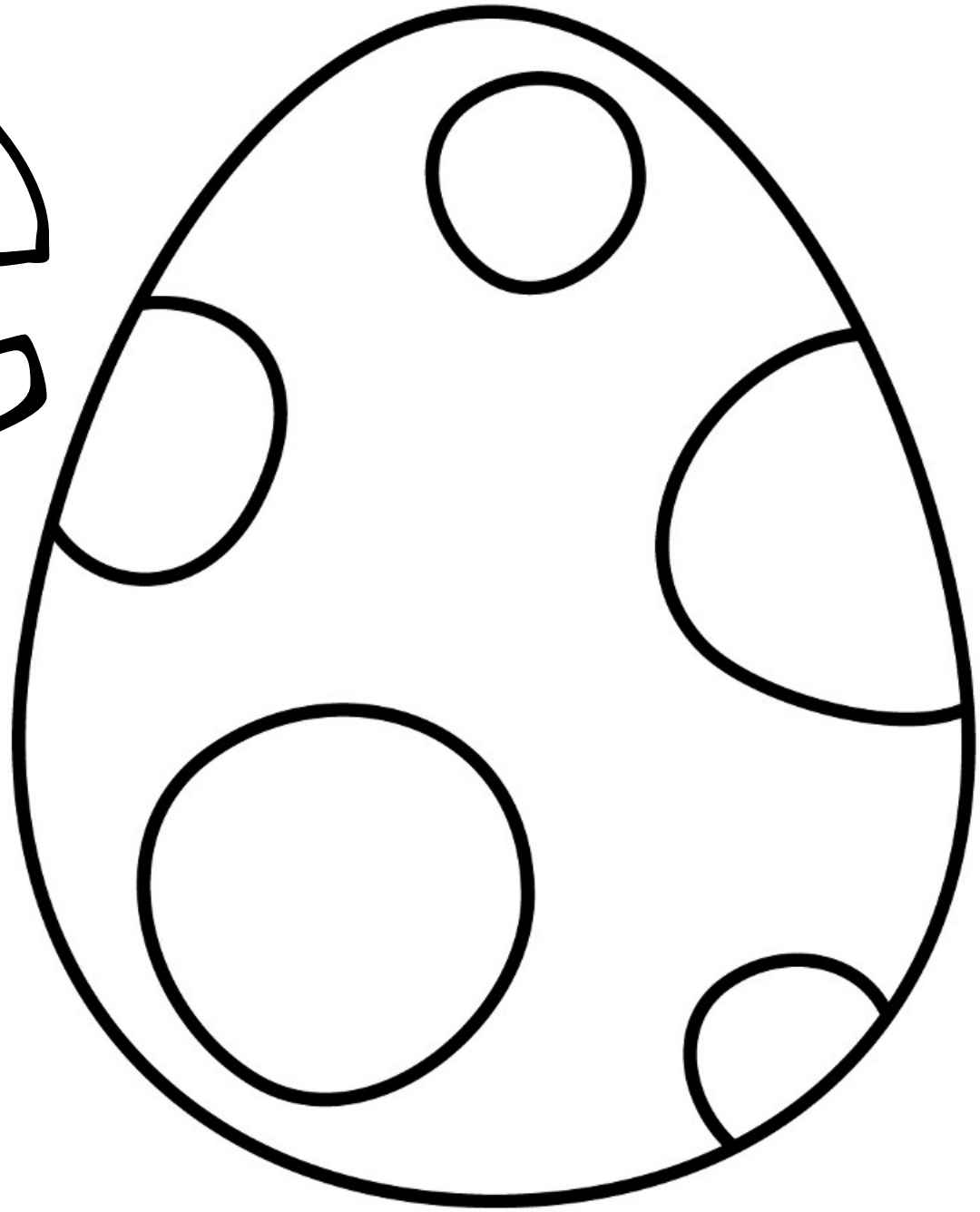

E is for

egg

Created by Cassie @ 3Dinosaurs.com

Pp

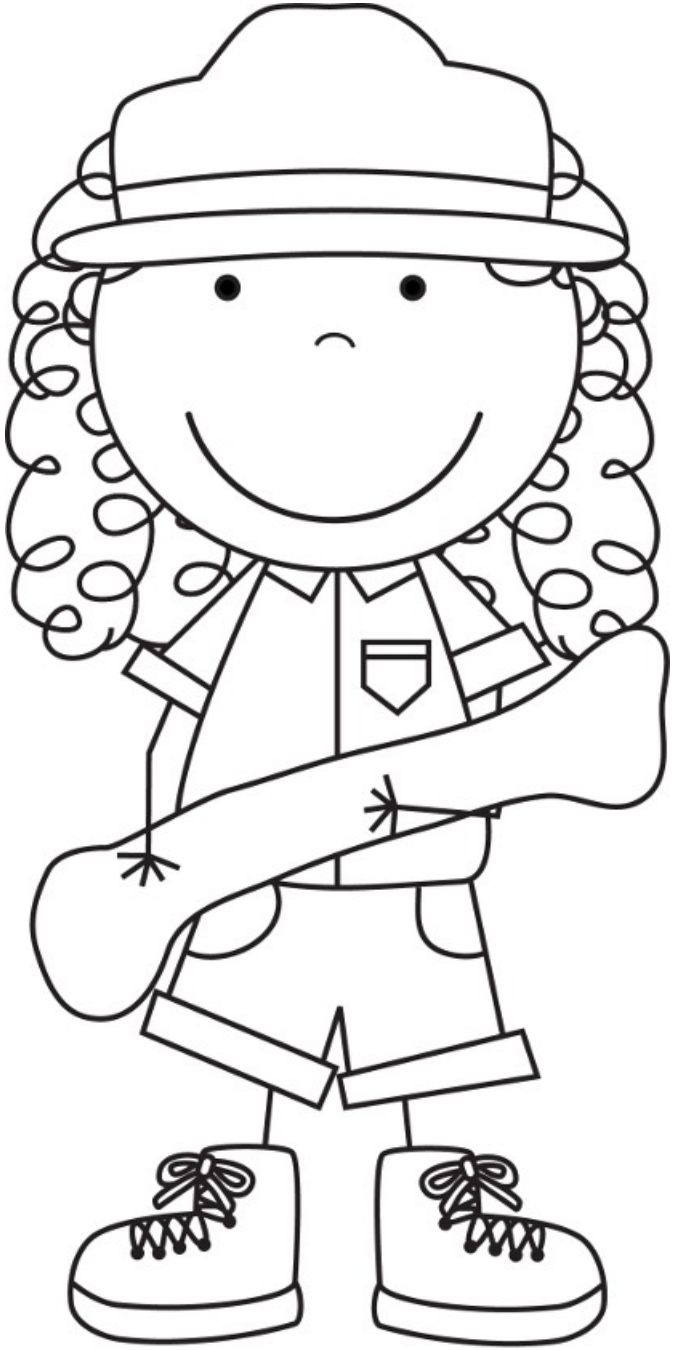

P is for

paleontologist

Created by Cassie @ 3Dinosaurs.com

Pp

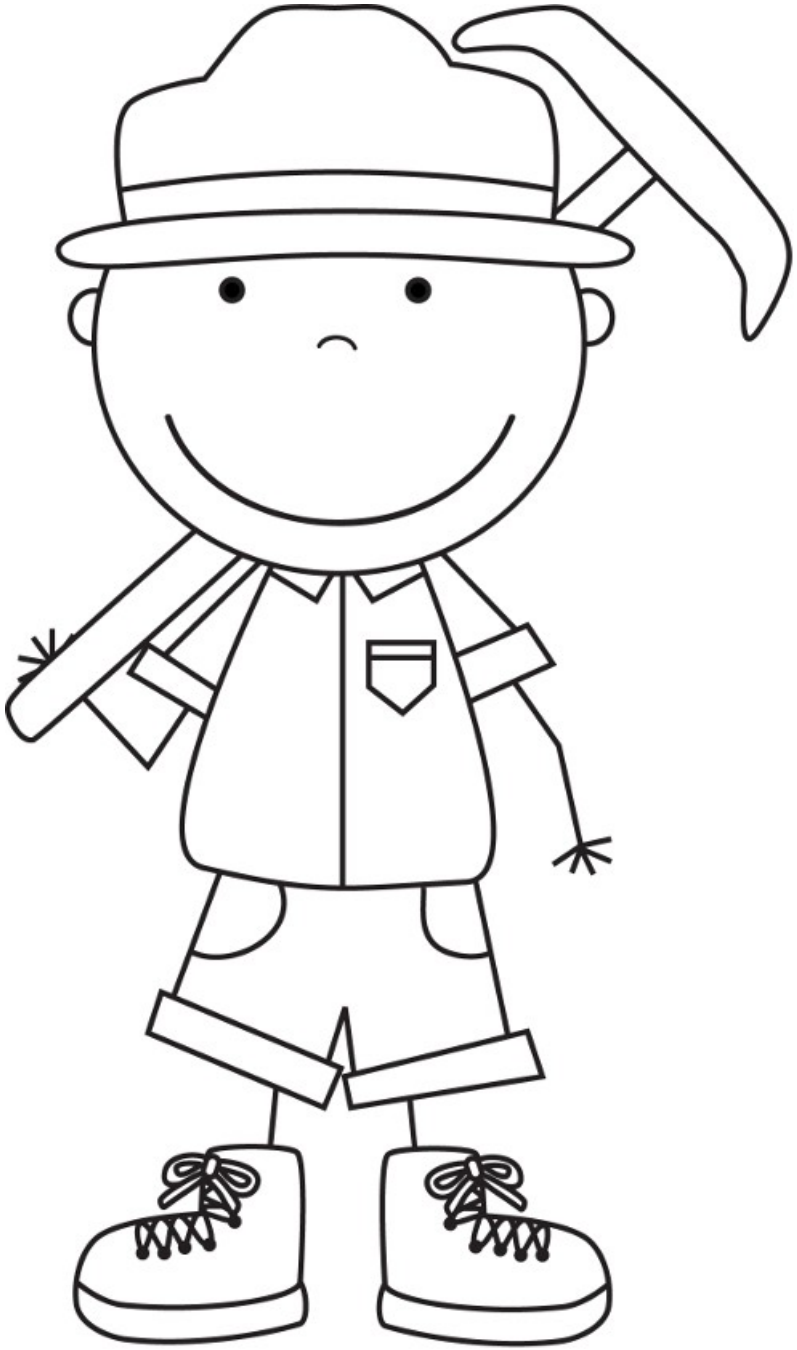

P is for

paleontologist

Created by Cassie @ 3Dinosaurs.com

Dinosaur Remains	Dinosaur

Cut out the items below and sort them.

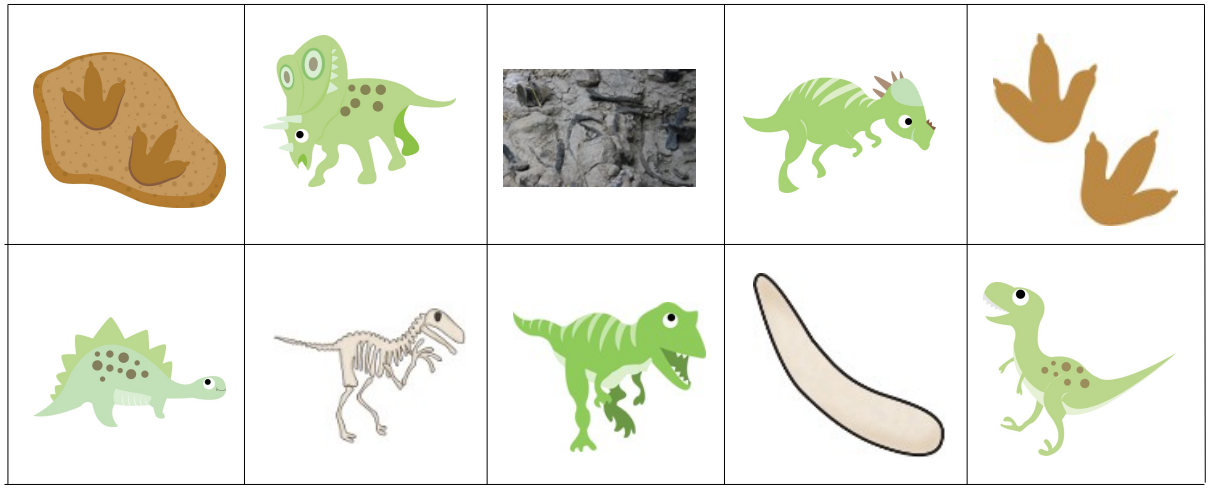

Created by Cassie @ 3Dinosaurs.com

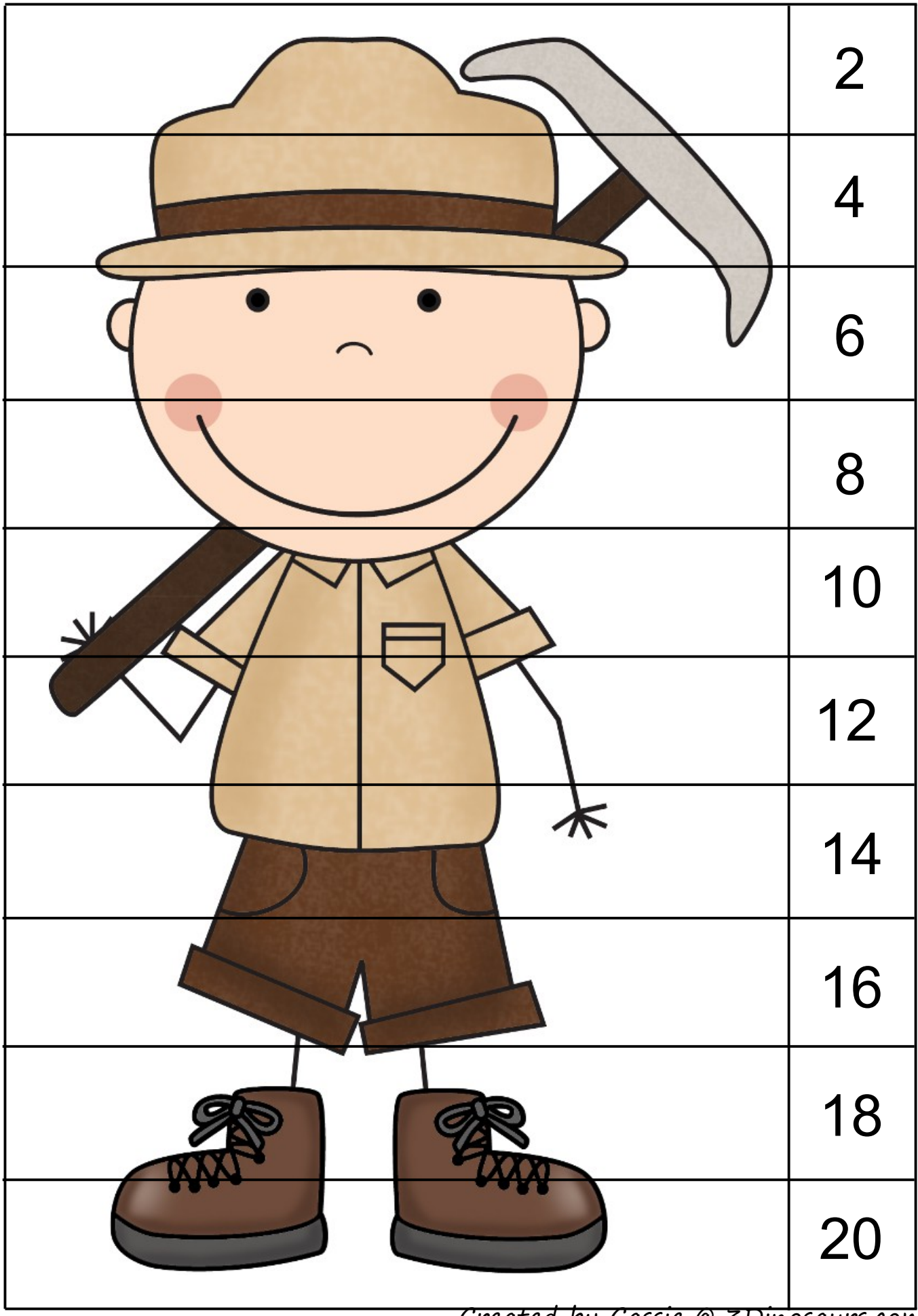

Created by Cassie @ 3Dinosaurs.com

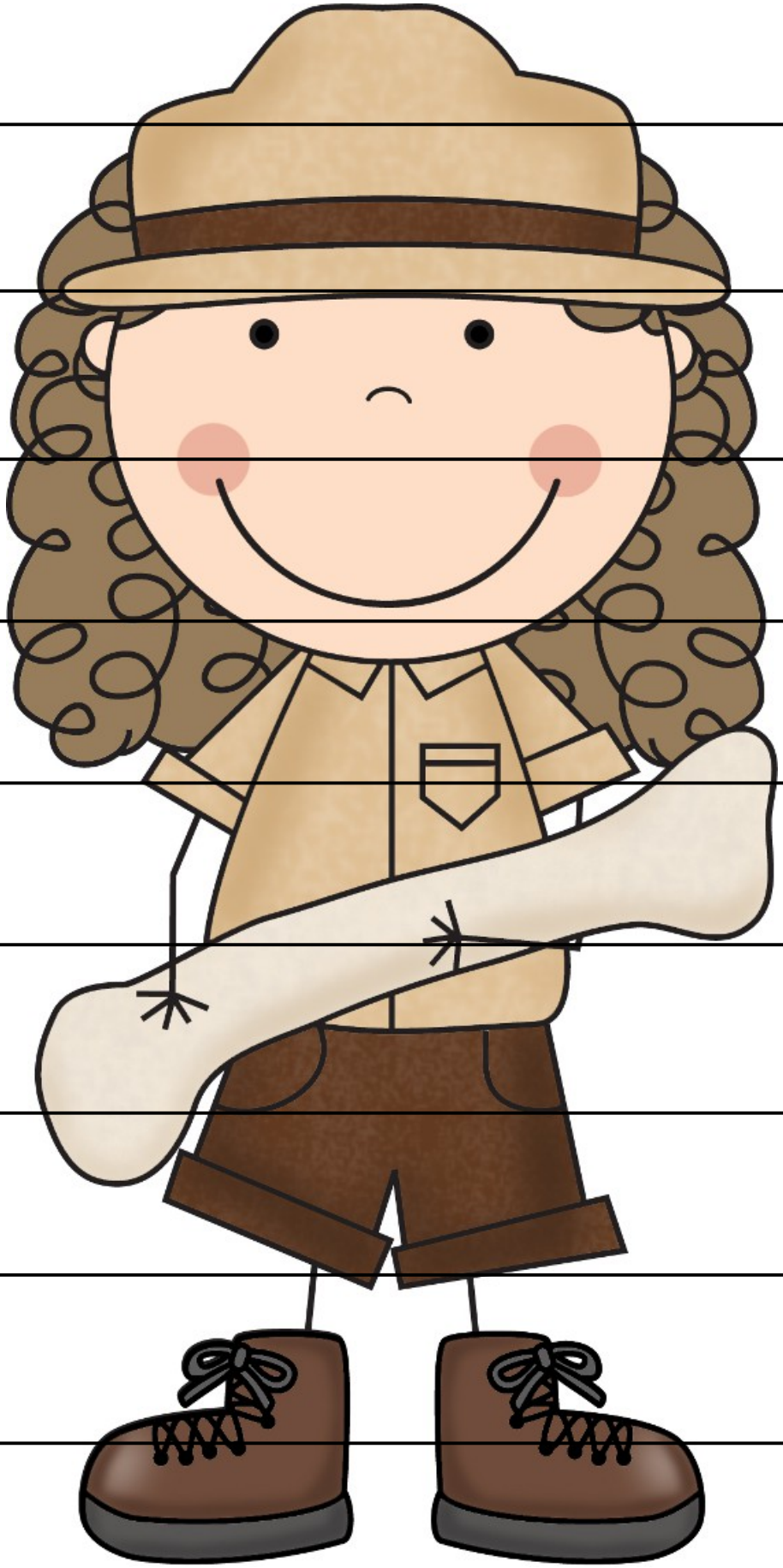

	2
	4
	6
	8
	10
	12
	14
	16
	18
	20

Created by Cassie @ 3Dinosaurs.com

T-Red Color by Size

Color the large t-rexs green.
Color the medium t-rexs brown.
Color the small t-rexs gray.

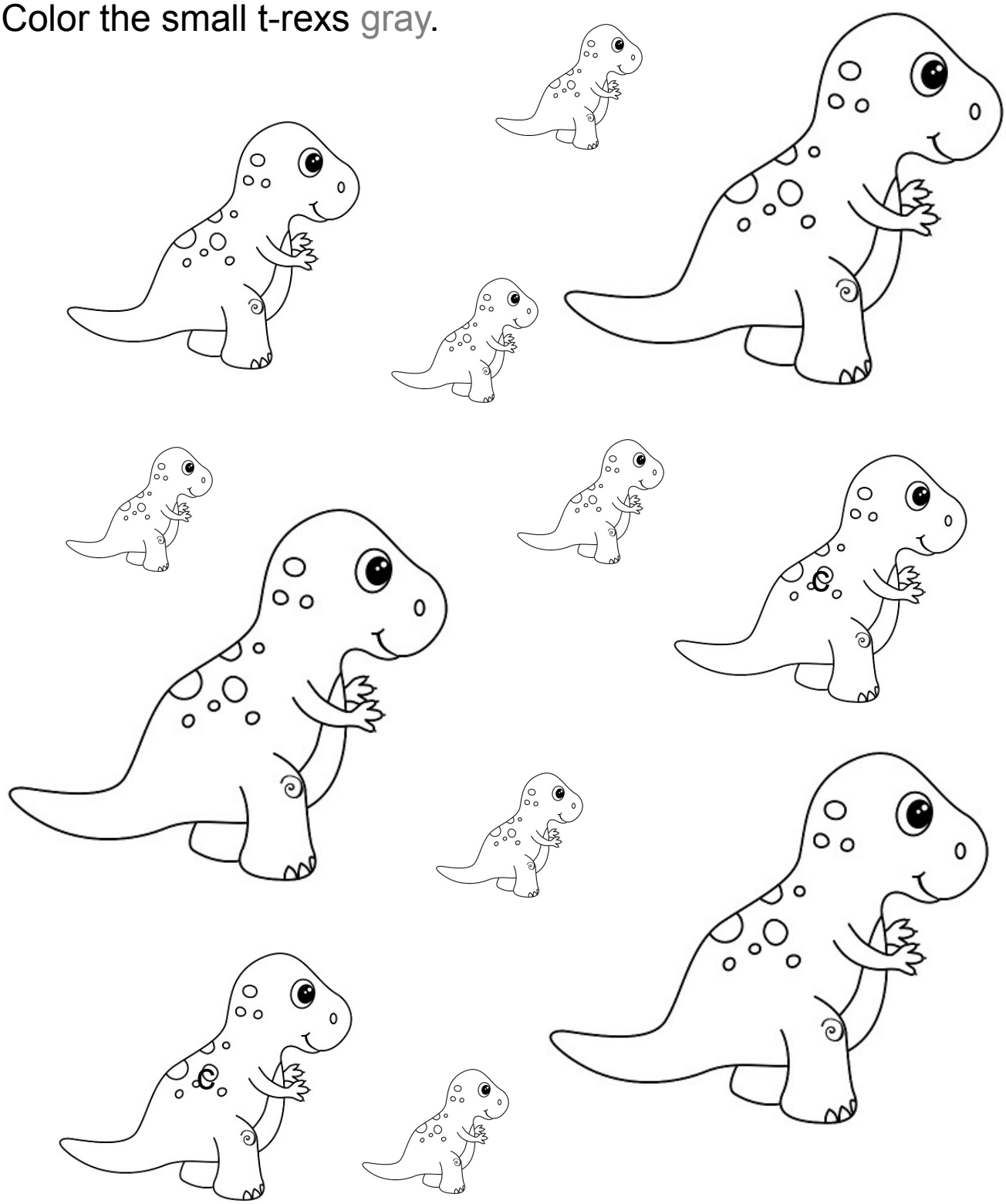

Created by Cassie @ 3Dinosaurs.com

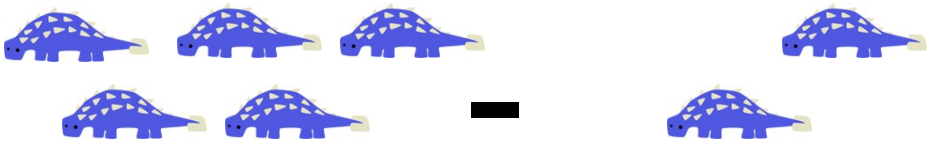

_____ - _____ = _____

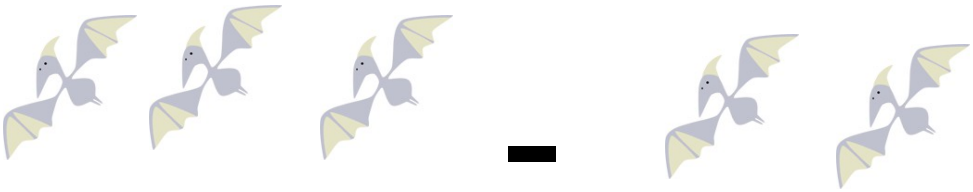

_____ - _____ = _____

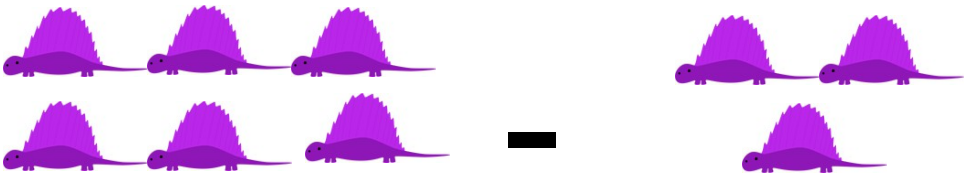

_____ - _____ = _____

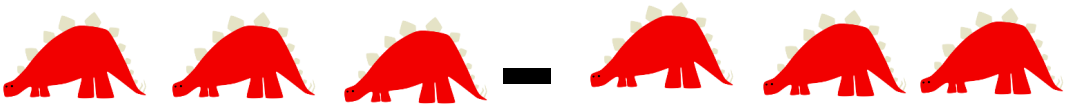

_____ - _____ = _____

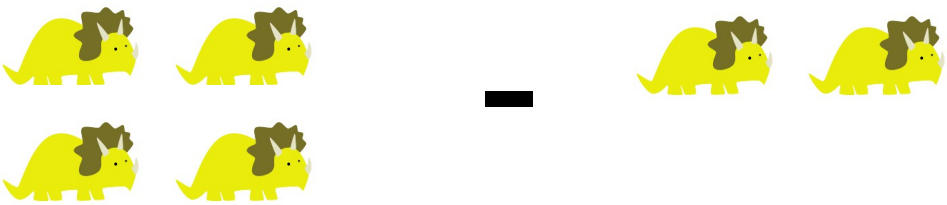

_____ - _____ = _____

Created by Cassie @ 3Dinosaurs.com

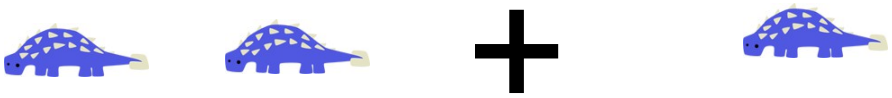

_____ + _____ = _____

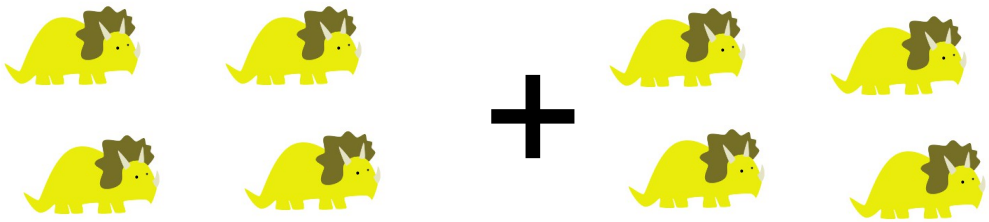

_____ + _____ = _____

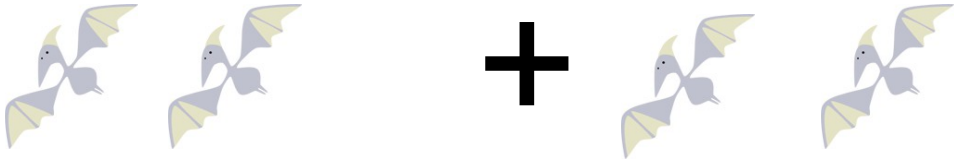

_____ + _____ = _____

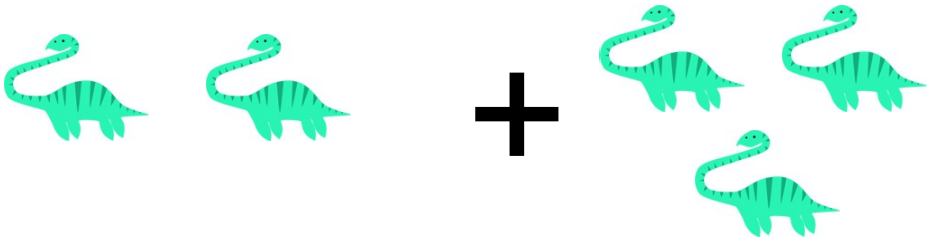

_____ + _____ = _____

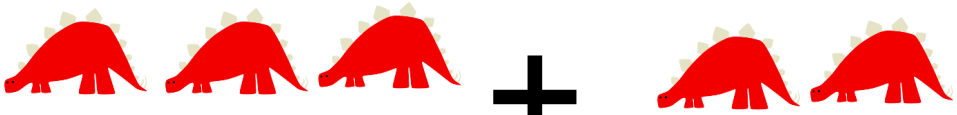

_____ + _____ = _____

Created by Cassie @ 3Dinosaurs.com

Dd

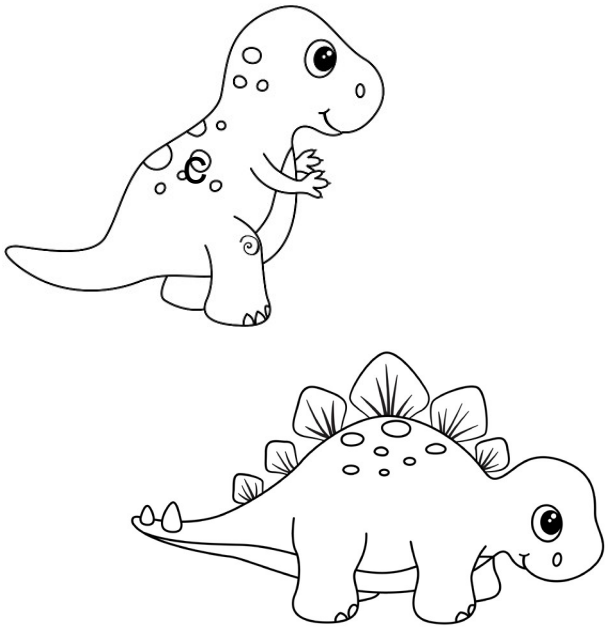

Color all the letter Dd's.

B D d D q d P u D c D D b b v D a f B P D O e D d d D d d

Created by Cassie @ 3Dinosaurs.com

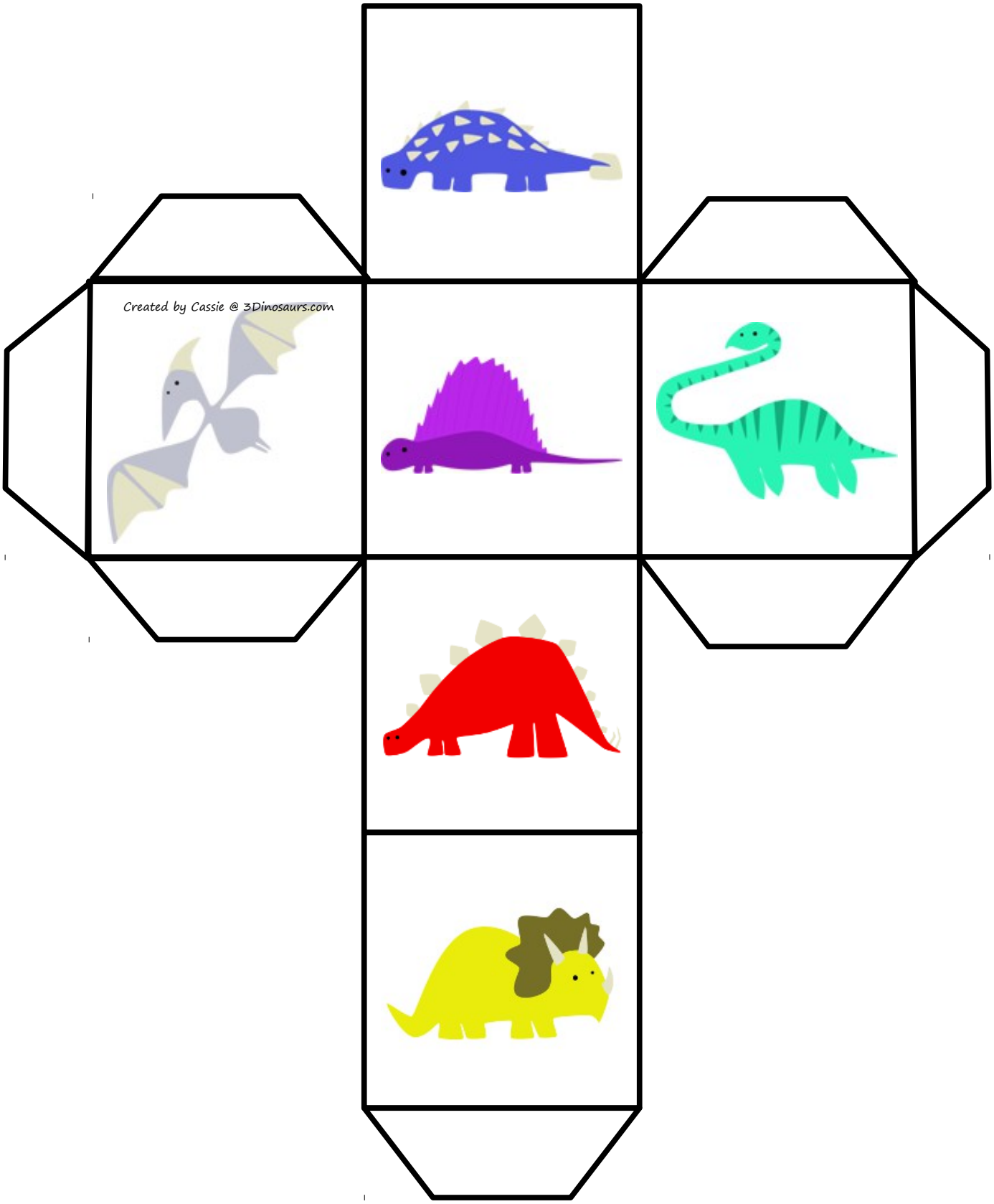

Cut out and fold to make a dice.

Created by Cassie @ 3Dinosaurs.com

Roll and Count Dinosaurs

5						
4						
3						
2						
1						
	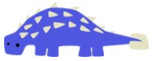	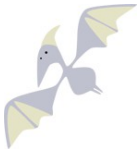	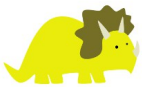	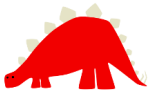	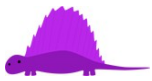	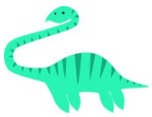

Created by Cassie @ 3Dinosaurs.com

Roll and Count Dinosaurs

10						
9						
8						
7						
6						
5						
4						
3						
2						
1						
	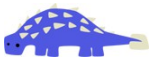	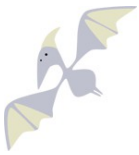	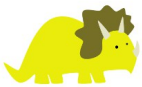	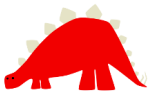	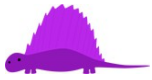	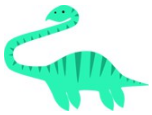

Created by Cassie @ 3Dinosaurs.com

Roll and Count Dinosaur Questions

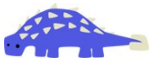 How many?___

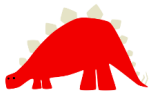 How many?___

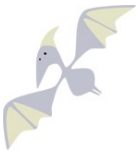 How many?___

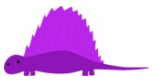 How many?___

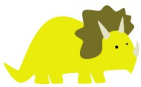 How many?___

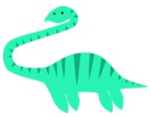 How many?___

Answer the following questions with the information above.

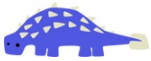 ___ > = < ___ 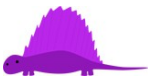

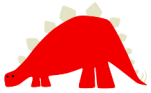 ___ > = < ___ 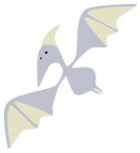

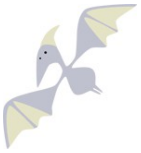 ___ > = < ___ 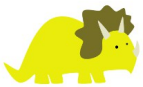

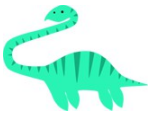 ___ > = < ___ 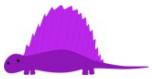

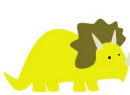 ___ + 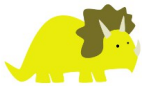 ___ =

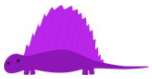 ___ + 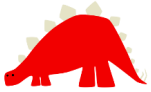 ___ =

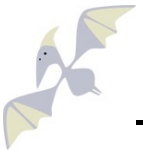 ___ + 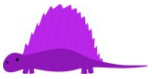 ___ =

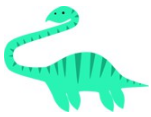 ___ + 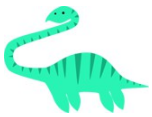 ___ =

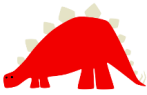 ___ + 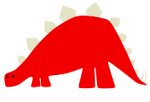 ___ =

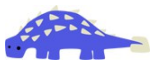 ___ + 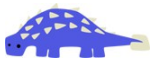 ___ =

Created by Cassie @ 3Dinosaurs.com

Roll and Count Dinosaur Questions

How many?___

How many?___

How many?___

How many?___

How many?___

How many?___

Answer the following questions with the information above.

___ > = < ___

___ > = < ___

___ > = < ___

___ > = < ___

___ + ___ =

___ + ___ =

___ + ___ =

___ + ___ =

___ + ___ =

___ + ___ =

Created by Cassie @ 3Dinosaurs.com

Roll and Count Dinosaur Questions

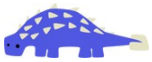 How many?___

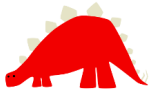 How many?___

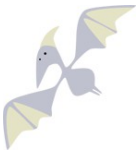 How many?___

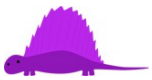 How many?___

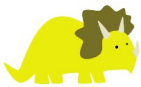 How many?___

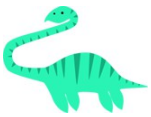 How many?___

Answer the following questions with the information above.

10 > = < ___ 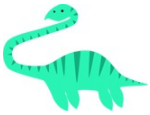

4 > = < ___ 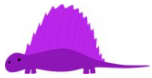

3 > = < ___ 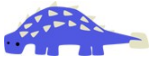

7 > = < ___ 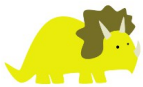

6 + 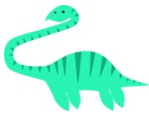 ___ =

8 + 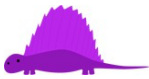 ___ =

12 + 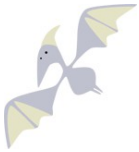 ___ =

9 + 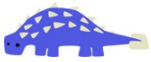 ___ =

7 + 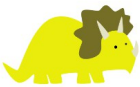 ___ =

1 + 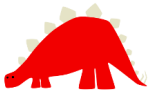 ___ =

Created by Cassie @ 3Dinosaurs.com

Volcano Math Fact Family

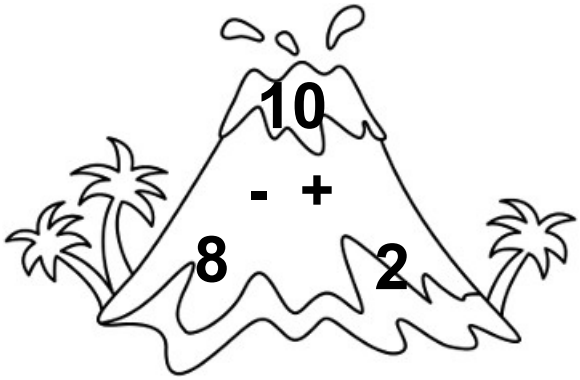

____ + ____ = ____
____ + ____ = ____
____ - ____ = ____
____ - ____ = ____

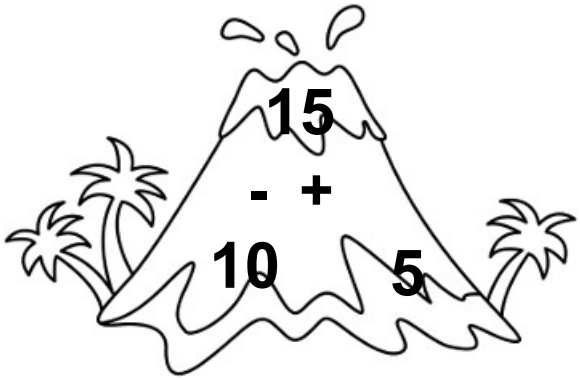

____ + ____ = ____
____ + ____ = ____
____ - ____ = ____
____ - ____ = ____

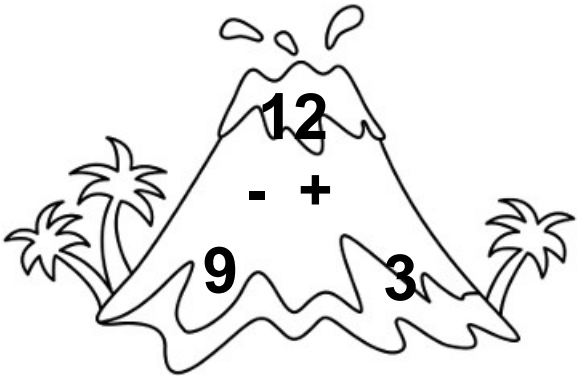

____ + ____ = ____
____ + ____ = ____
____ - ____ = ____
____ - ____ = ____

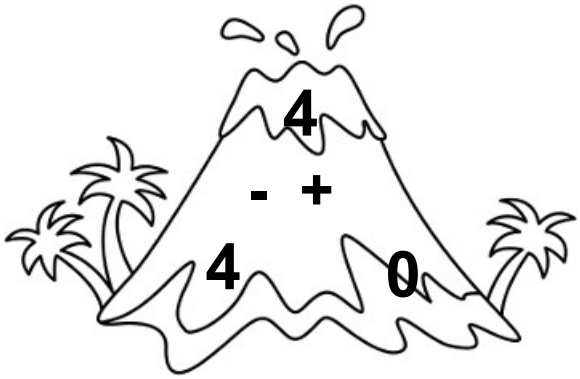

____ + ____ = ____
____ + ____ = ____
____ - ____ = ____
____ - ____ = ____

Created by Cassie @ 3Dinosaurs.com